Nomen_____

Hodie Est_____

ROMAN GEOGRAPHY

1. LOCATE THESE GEOGRAPHICAL TERMS ON THE COMPLETE MAPS.
2. FILL IN THE BLANK MAPS WITH THESE TERMS.
3. COLOR THE AREAS WHEN DIRECTED.

ITALIA

Roma	Tiberis	Corsica
Ostia	Alpes	Sicilia
Pompeii	Appenninus Mons	Sardinia
Brundisium	Mons Aetna	Via Appia
Carthago	Neapolis	Mare Nostrum (Mediterraneum)
	Vesuvius	Mare Tyrrhenum
		Mare Hadriaticum

THE ROMAN EMPIRE

Italia	flavus	(yellow)
Germania	viridis	(green)
Gallia	ruber	(red)
Hispania	flavus	
Asia	viridis	
Roma	niger	(black)
Aegyptus	fuscus	(dark brown)
Africa	ruber	
Graecia	purpura	
Illyricum	fuscus	
Britannia	purpura	
Dacia	flavus	
Mare Nostrum	caeruleus	(dark blue /blue-green)
Sicilia	ruber	

THE HILLS OF ROME

Mons Capitolinus	C
Mons Caelius	C
Mons Aventinus	A
Mons Palatinus	P
Mons Quirinalis	Q
Collis Viminalis	V
Collis Esquilinus	E

Circus Maximus, Tiber Island, Vatican Hill, Campus Martius, Tiber River

THE ROMAN CITY

Colosseum (Flavian Amphitheater)
Circus Maximus
Pons Sublicius
Insula Tiberis (Tiber Island)
Flumen Tiberis

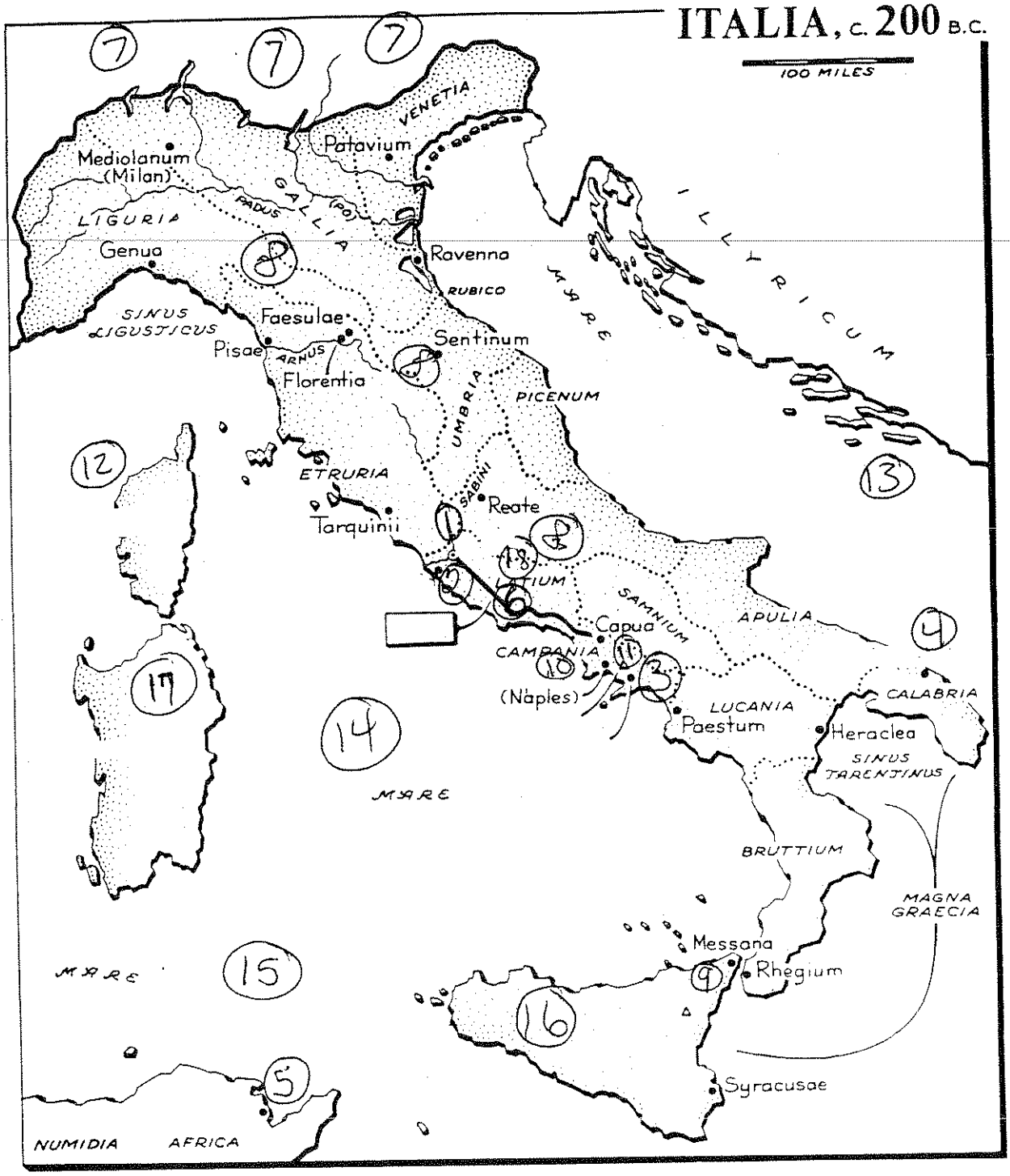

Where would the Pantheon be?

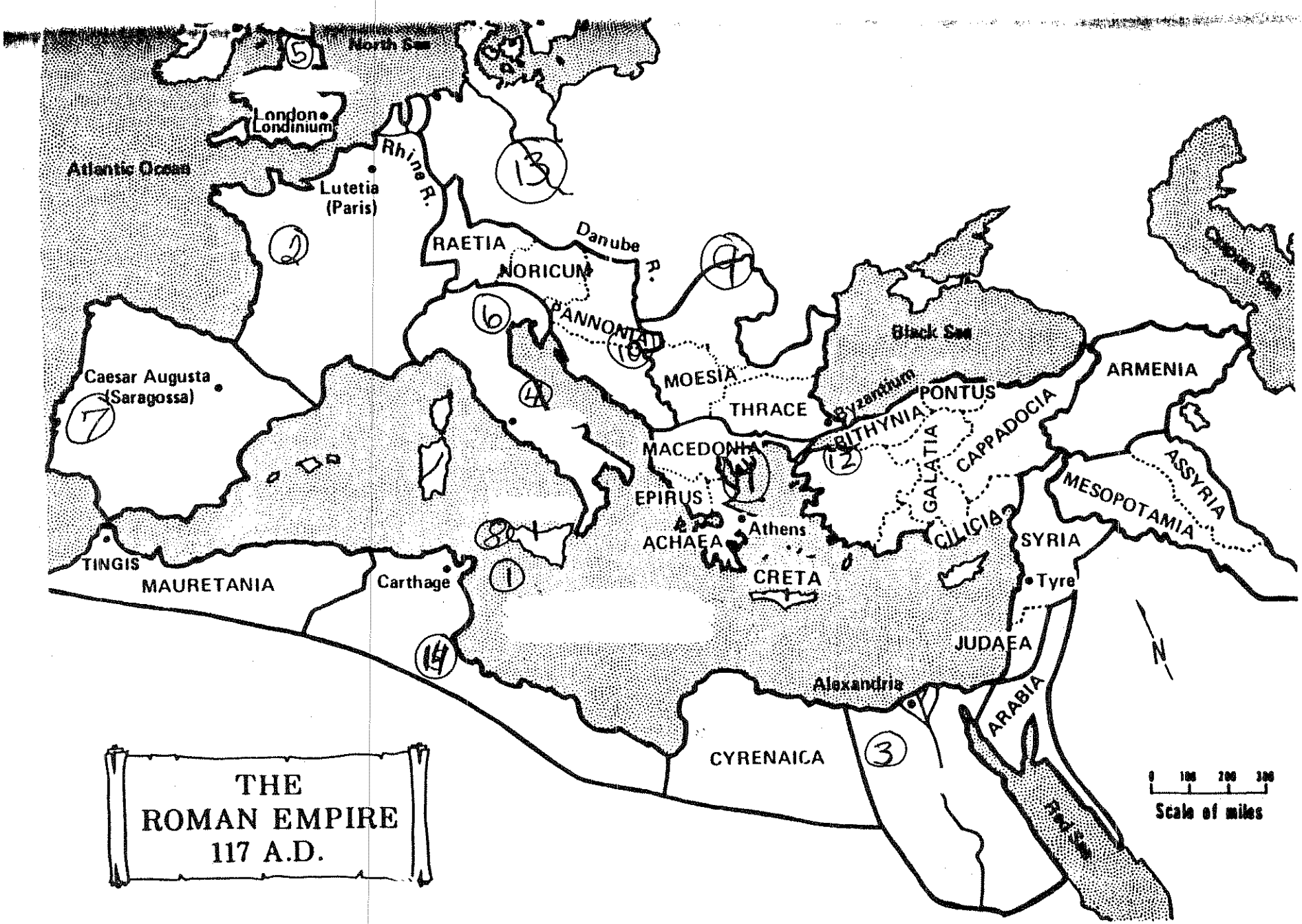

ITALIA, c. 200 B.C.
100 MILES
VENETIA
Patavium
Mediolanum (Milan)
LIGURIA
PADUS (PO)
GALLIA
Genua
Ravenna
RUBICO
ILLYRICUM
MARE
SINUS LIGUSTICUS
Faesulae
Pisae
ARNUS
Florentia
Sentinum
UMBRIA
PICENUM
ETRURIA
SABINI
Reate
Tarquinii
LATIUM
SAMNIUM
APULIA
Capua
CAMPANIA
(Naples)
LUCANIA
Paestum
CALABRIA
Heraclea
SINUS TARENTINUS
MARE
BRUTTIUM
MAGNA GRAECIA
Messana
Rhegium
MARE
Syracusae
NUMIDIA
AFRICA

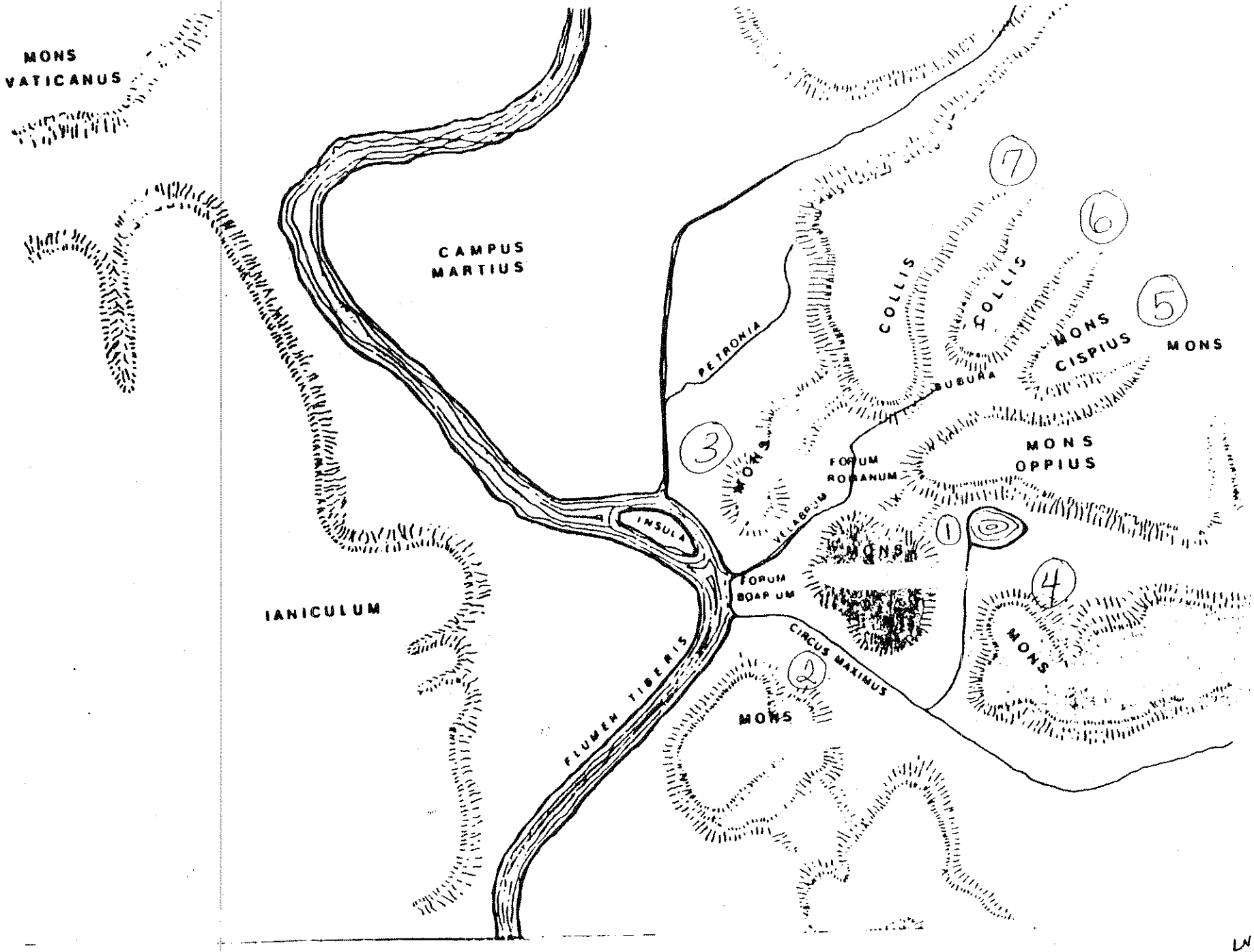

THE
ROMAN EMPIRE
117 A.D.

MONS VATICANUS
CAMPUS MARTIUS
IANICULUM
FLUMEN TIBERIS
INSULA
PETRONIA
MONS
VELABRUM
FORUM BOARIUM
FORUM ROMANUM
CIRCUS MAXIMUS
COLLIS
COLLIS
SUBURA
MONS CISPIUS
MONS
MONS OPPIUS
MONS
MONS
MONS
1
2
3
4
5
6
7

1.
2.
3.
4.
5.
6.
7.

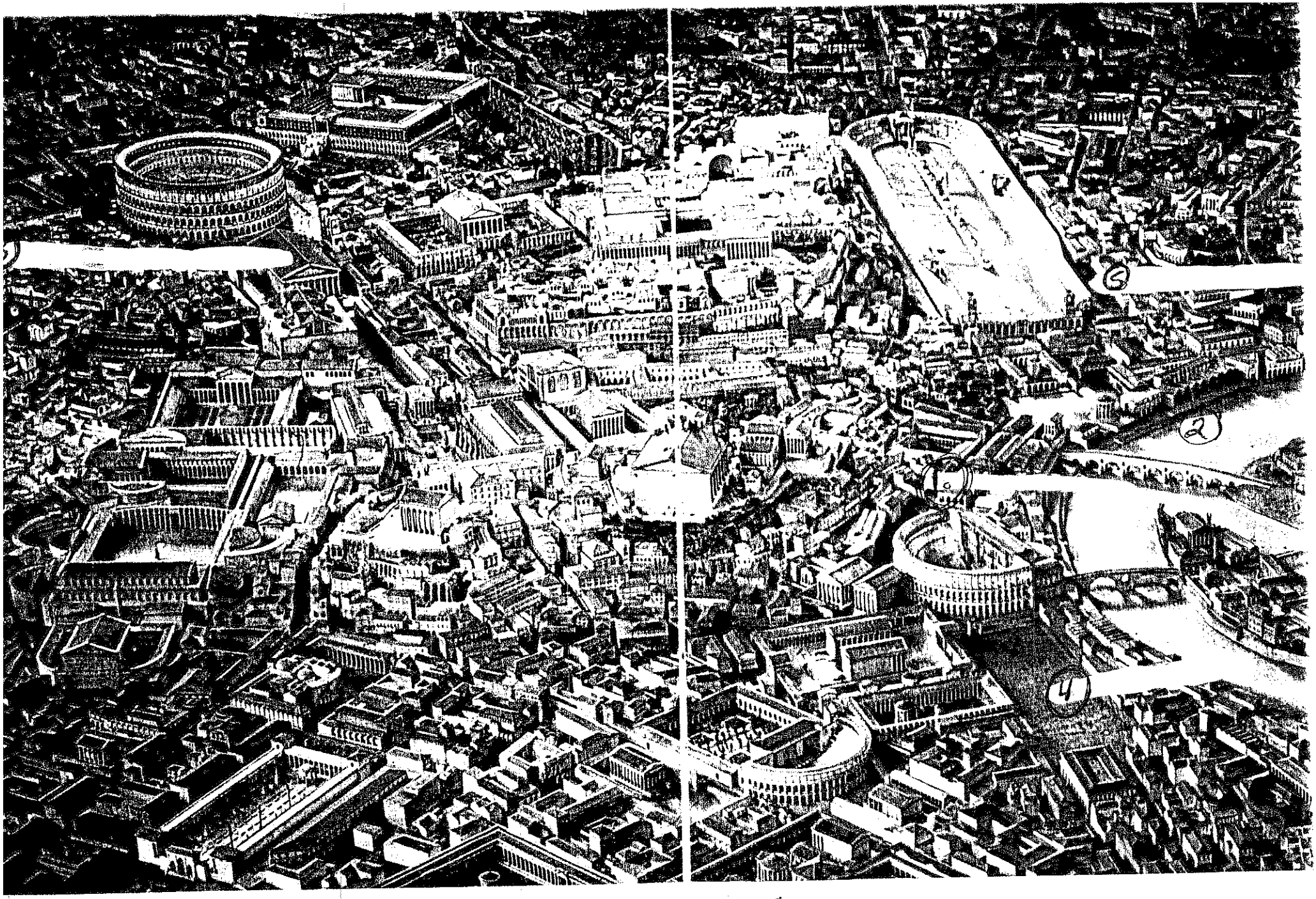

1. _____

2. _____

3. _____

4. _____

5. _____